More free resources available on https://shapeshire.com

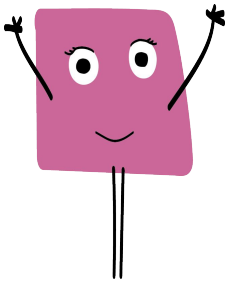

Numbers (1-10)

Let's learn more about numbers

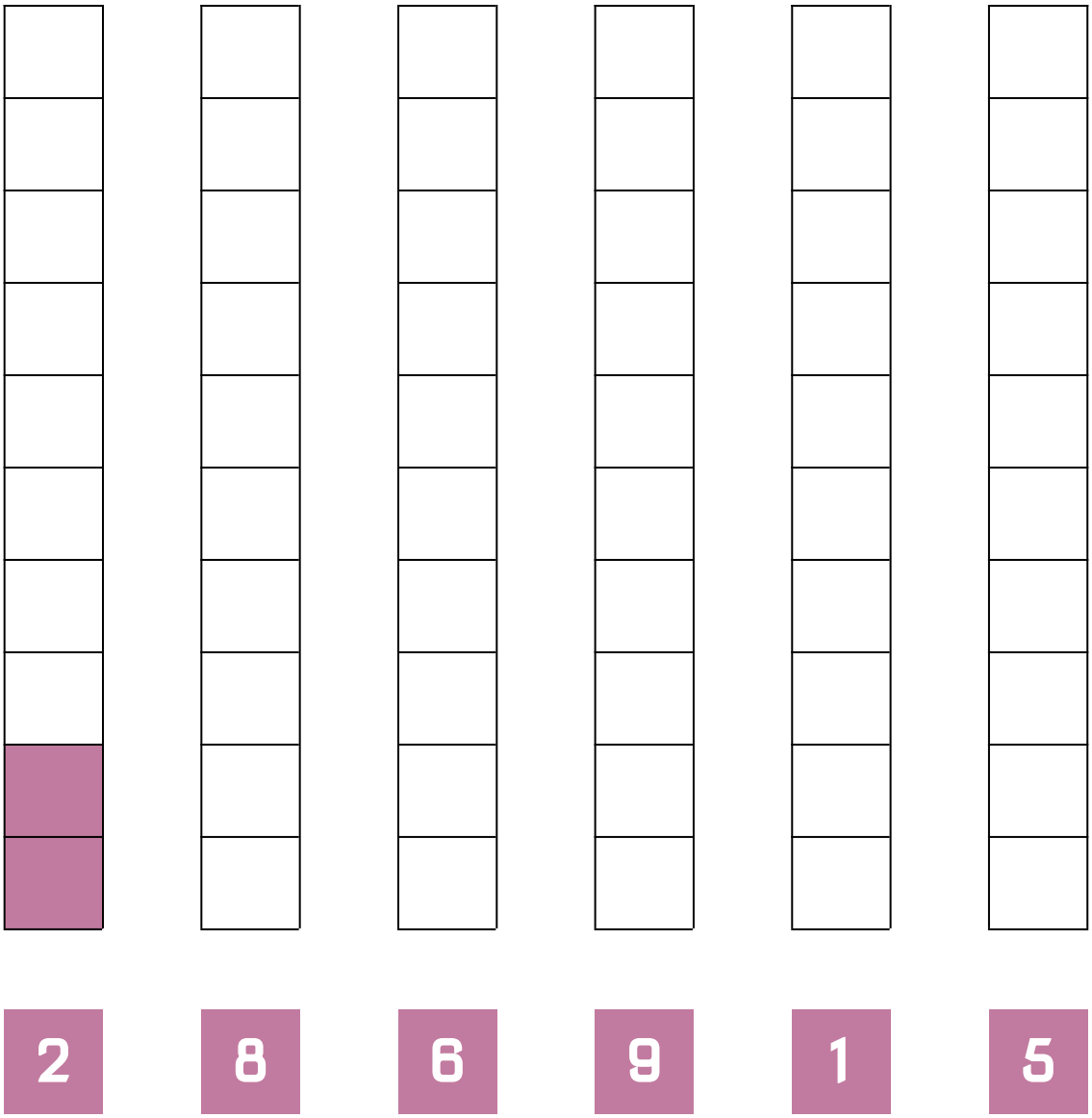

Color the correct number of squares for each number:

© 2023 shapeshire.com, all rights reserved

More free resources available on https://shapeshire.com

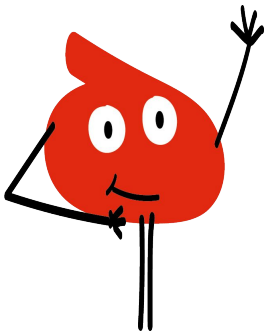

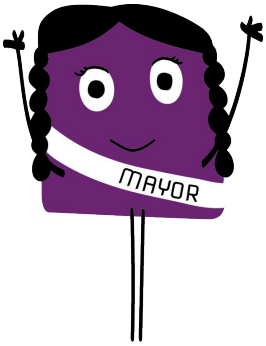

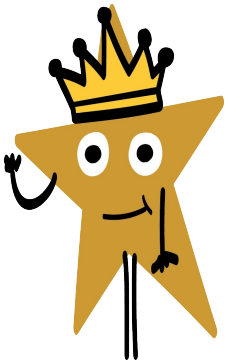

Solutions

Spoilers ahead!

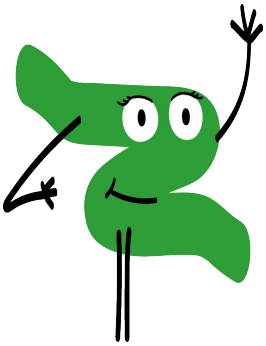

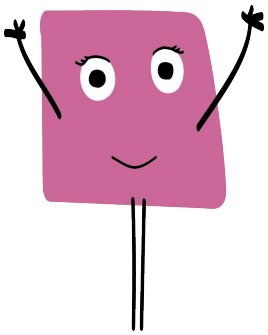

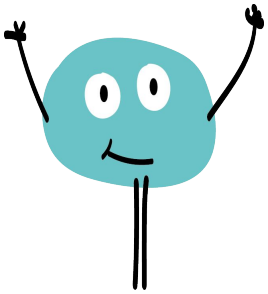

© 2023 shapeshire.com, all rights reserved

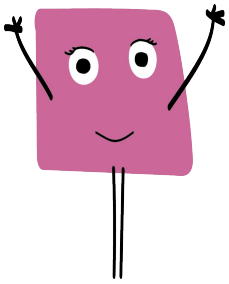

Numbers (1-10)

Let's learn more about numbers

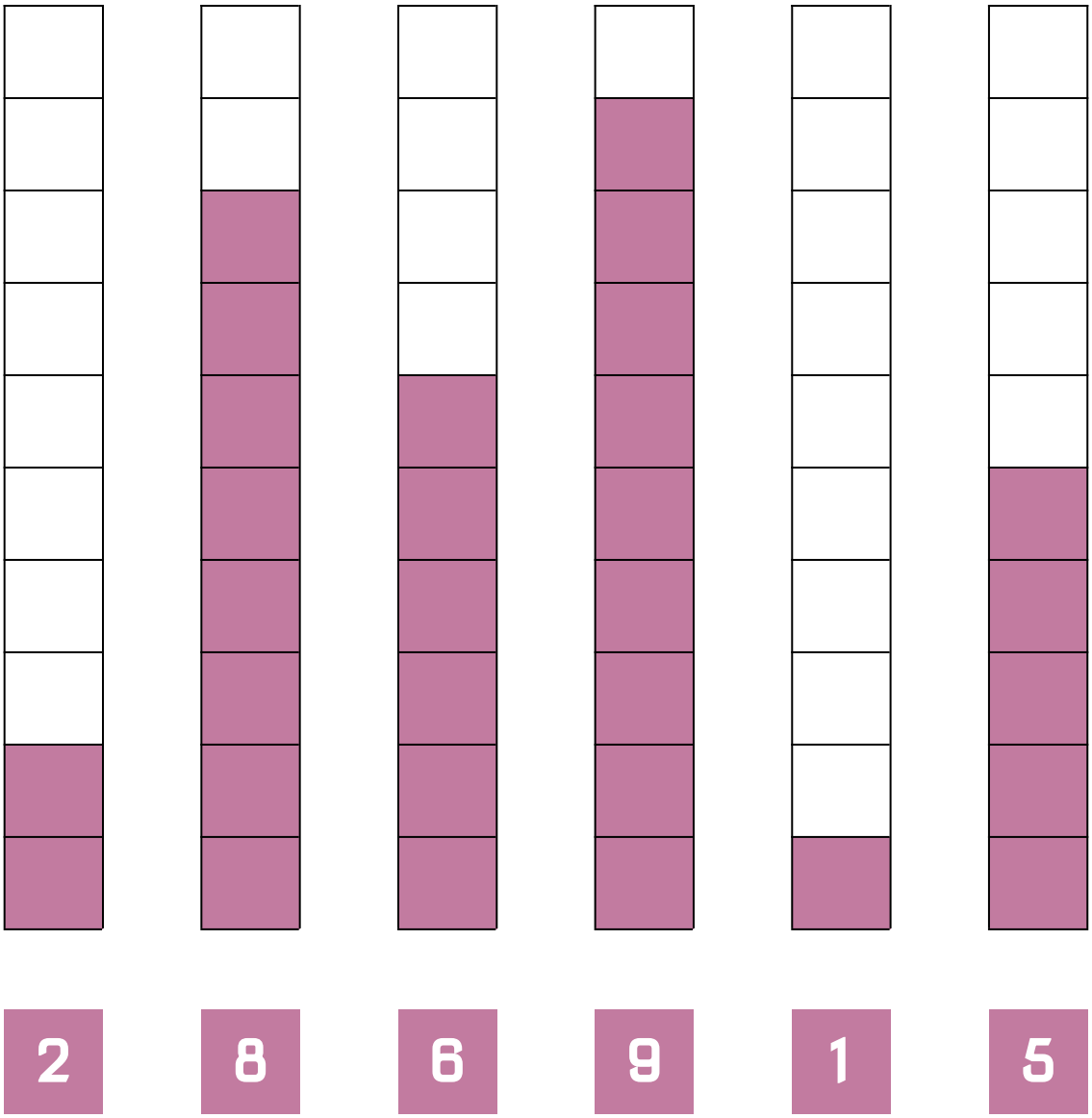

Color the correct number of squares for each number:

© 2023 shapeshire.com, all rights reserved